How Many Tens and Ones?

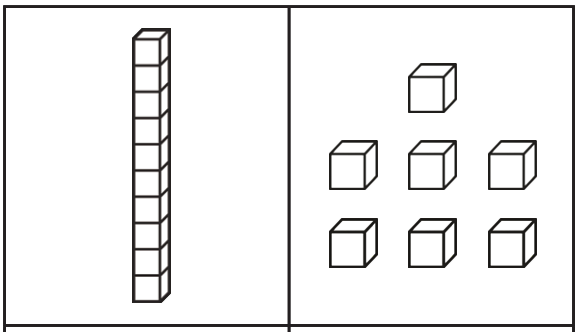

tens	ones

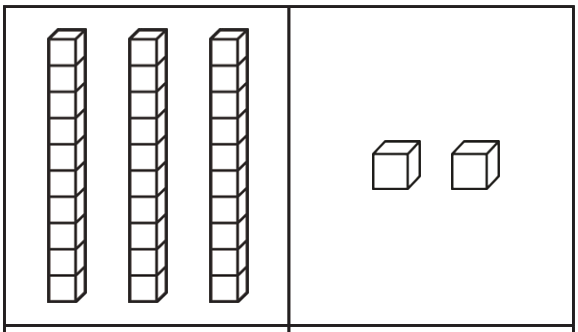

tens	ones

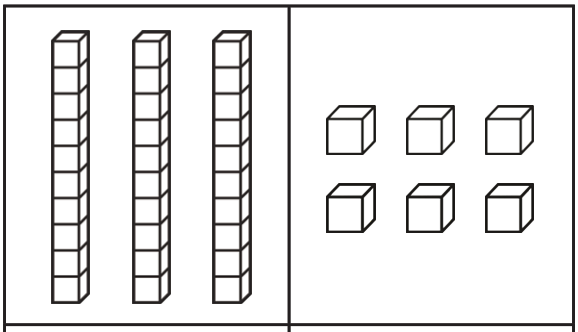

tens	ones

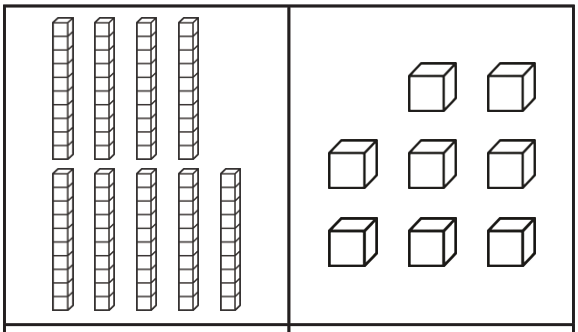

tens	ones

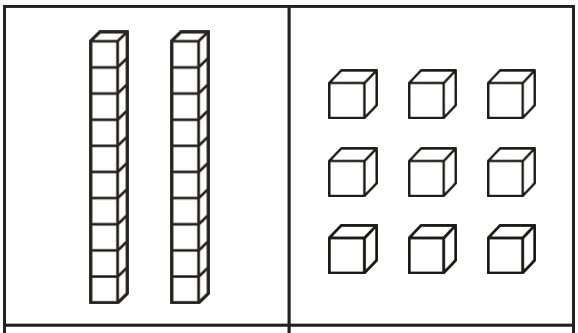

tens	ones

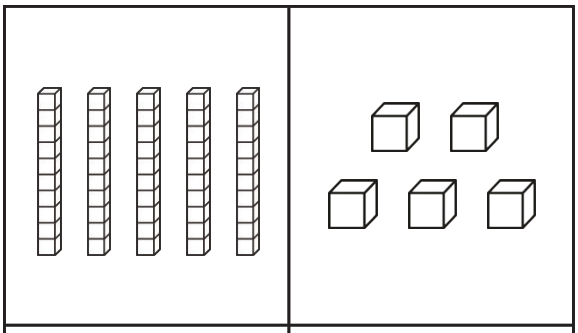

tens	ones